Name:

ai or ay?
Word Building

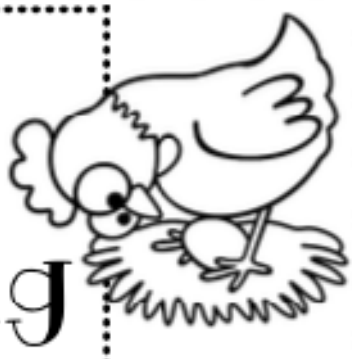

Choose a card. Build the word. Write the word under the correct digraph.

ai	ay

Copyright © 2019 Amanda Taylor

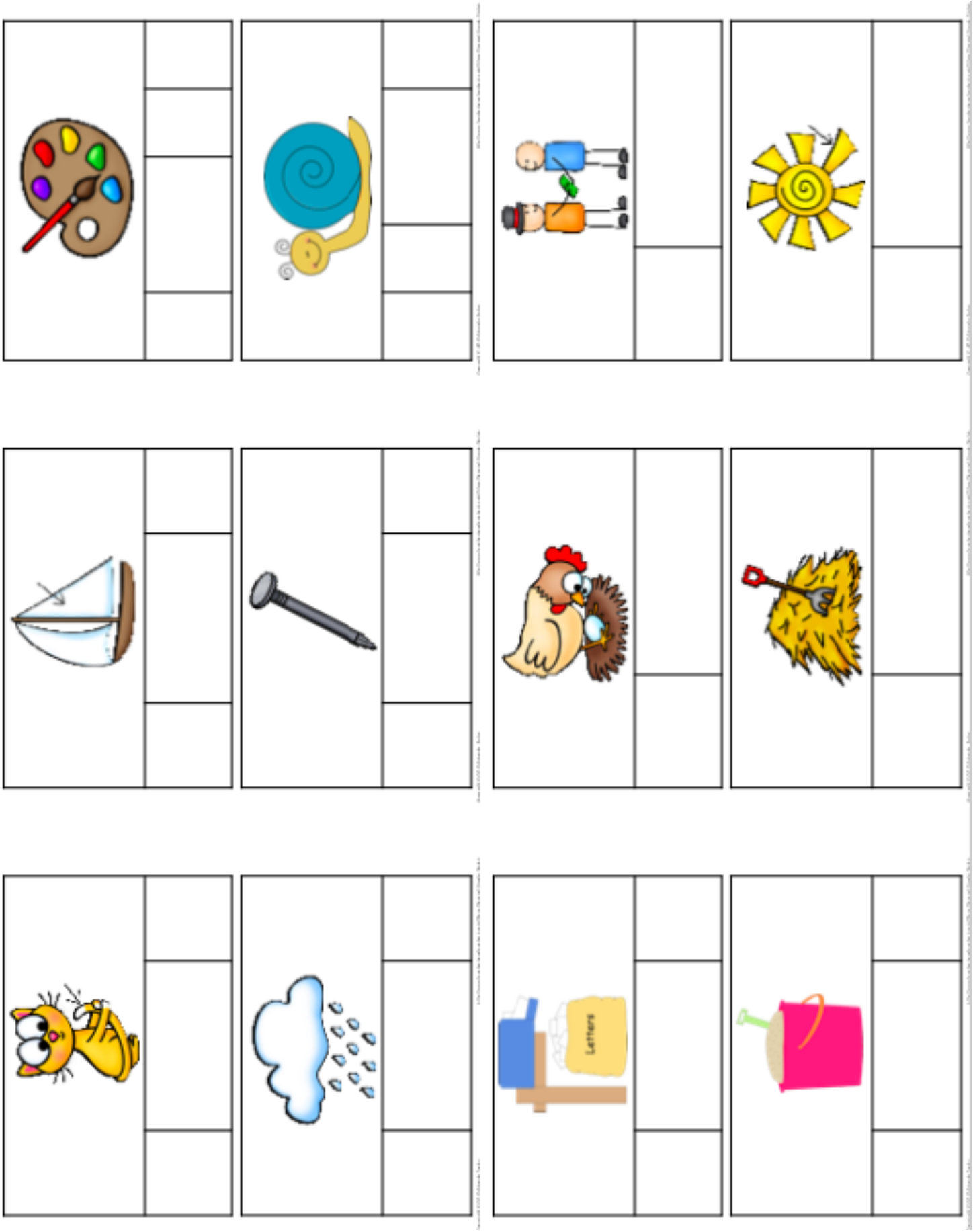

Stage One Worksheets - Week 2 Term Three

Soft 'g' Sound

Hard 'g' Sound

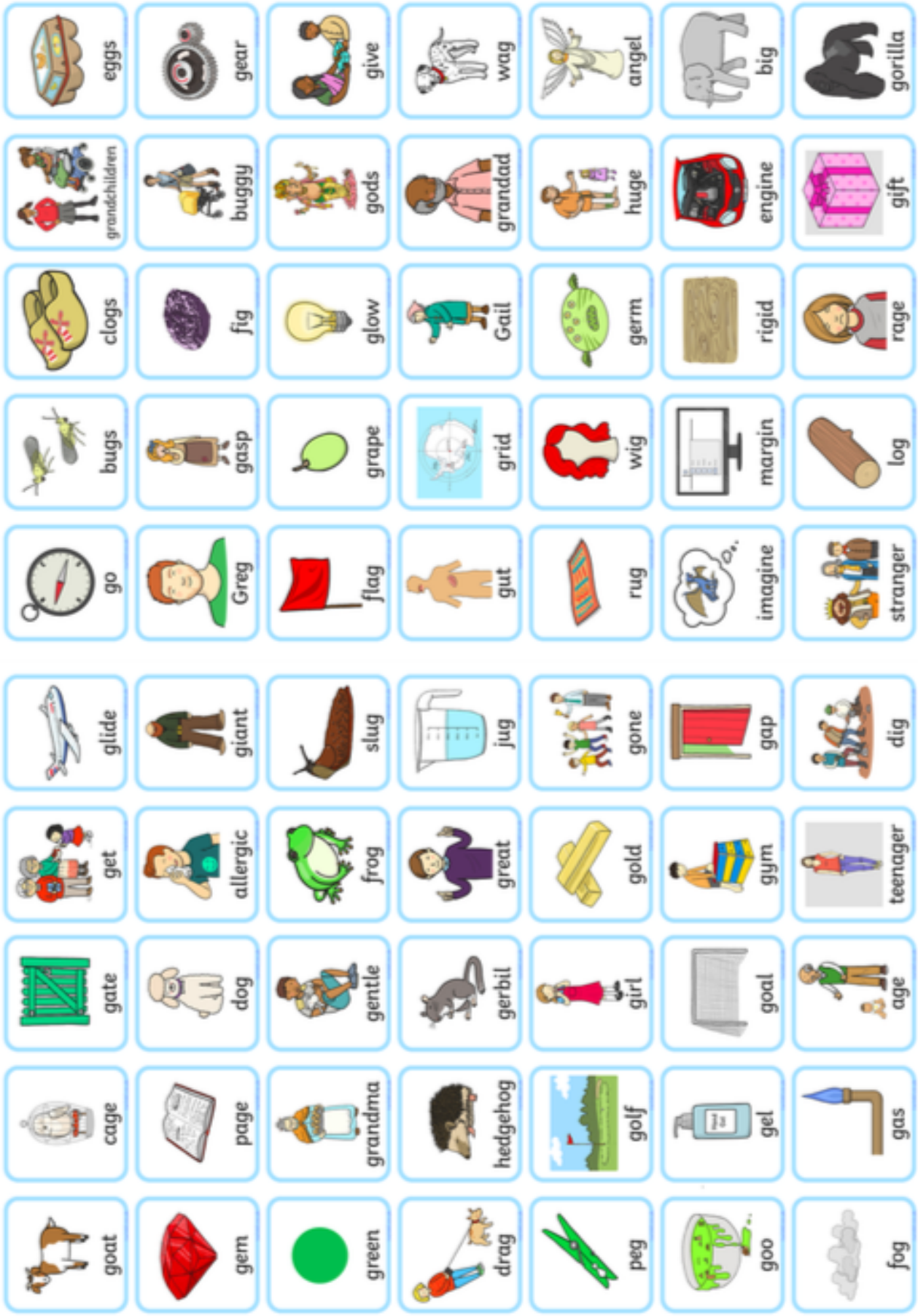
eggs
gear
give
wag
angel
big
gorilla
grandchildren
buggy
gods
grandad
huge
engine
gift
clogs
fig
glow
Gail
germ
rigid
rage
bugs
gasp
grape
grid
wig
margin
log
go
Greg
flag
gut
rug
imagine
stranger
glide
giant
slug
jug
gone
gap
dig
get
allergic
frog
great
gold
gym
teenager
gate
dog
gentle
gerbil
girl
goal
age
cage
page
grandma
hedgehog
golf
gel
gas
goat
gem
green
drag
peg
goo
fog

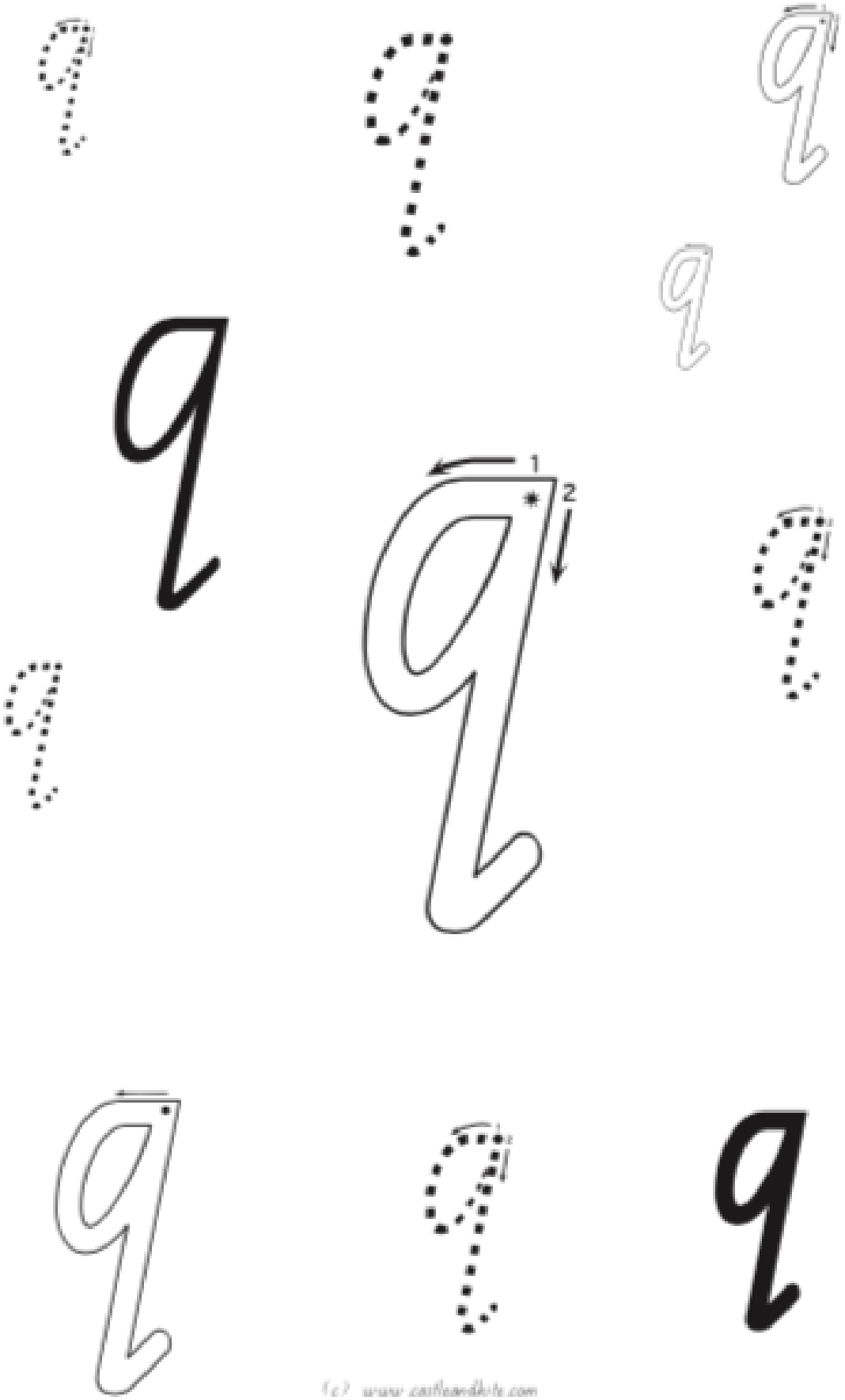

Q

q

Q q Q q

The queen hid quietly under the quilt.

1
2
(c) www.castleandkids.com

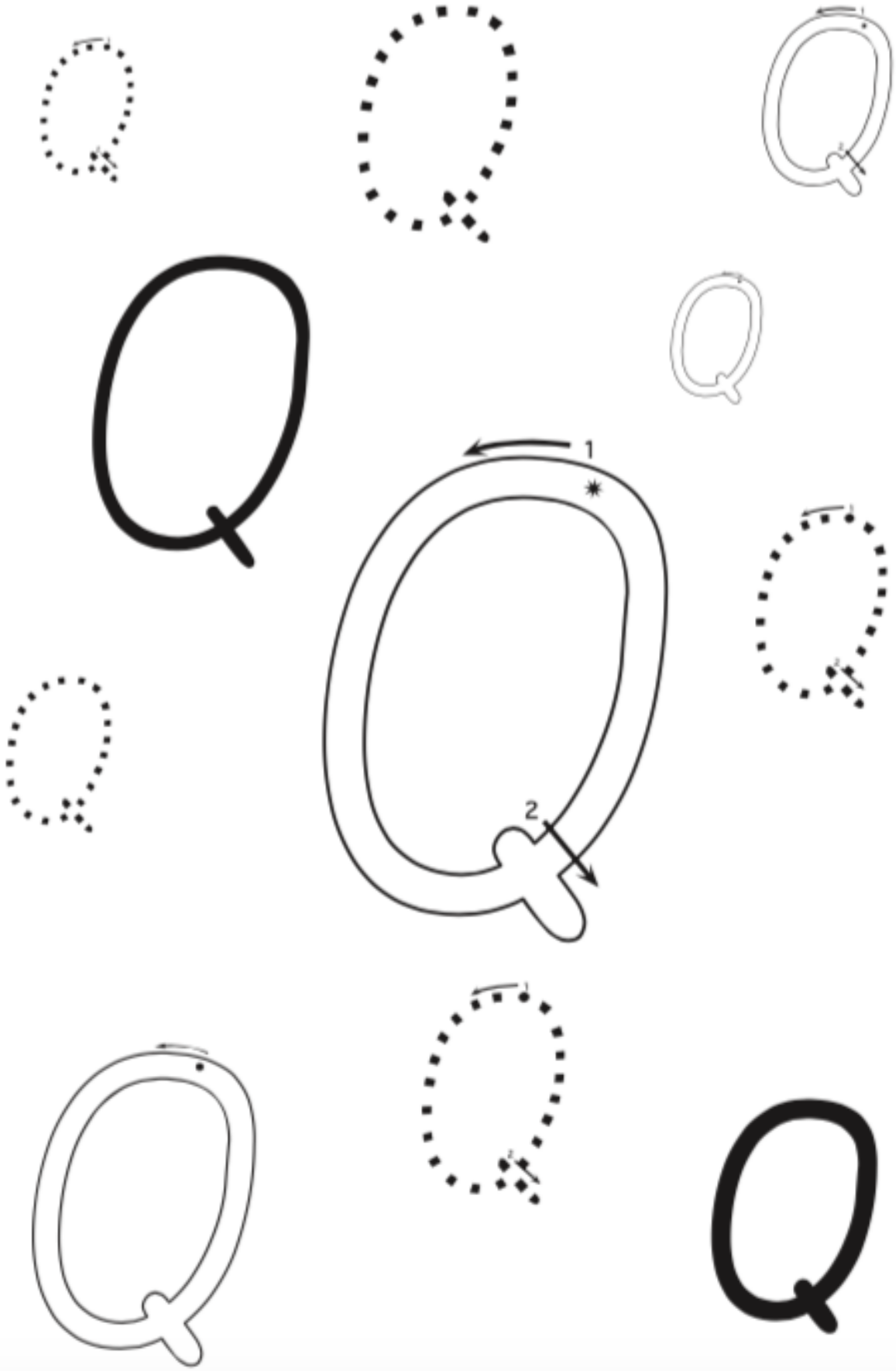
1
2

Name _____ Date _____

Simple Procedure Text Writing Scaffold

Title

Materials/Equipment/Ingredients

Steps

1.

2.

3.

4.

Hundreds Chart

1	2	3	4	5	6	7	8	9	10
11	12	13	14	15	16	17	18	19	20
21	22	23	24	25	26	27	28	29	30
31	32	33	34	35	36	37	38	39	40
41	42	43	44	45	46	47	48	49	50
51	52	53	54	55	56	57	58	59	60
61	62	63	64	65	66	67	68	69	70
71	72	73	74	75	76	77	78	79	80
81	82	83	84	85	86	87	88	89	90
91	92	93	94	95	96	97	98	99	100

Name: _____

2-D Shapes

Directions: Count and write the number of sides and vertices (corners) on each shape.

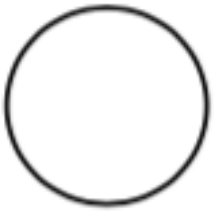 Circle ___ sides ___ vertices	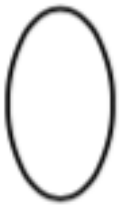 Oval ___ sides ___ vertices	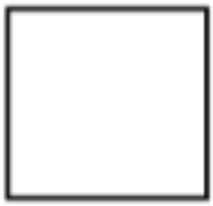 Square ___ sides ___ vertices
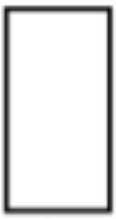 Rectangle ___ sides ___ vertices	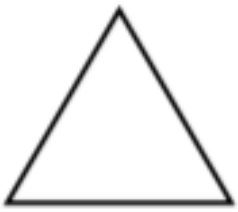 Triangle ___ sides ___ vertices	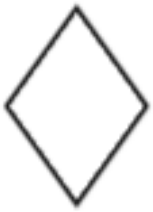 Rhombus ___ sides ___ vertices
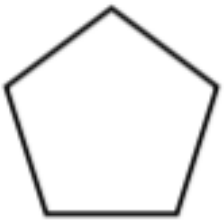 Pentagon ___ sides ___ vertices	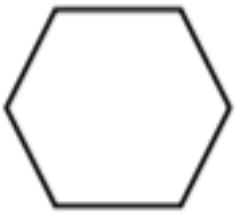 Hexagon ___ sides ___ vertices	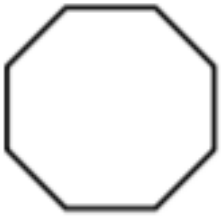 Octagon ___ sides ___ vertices

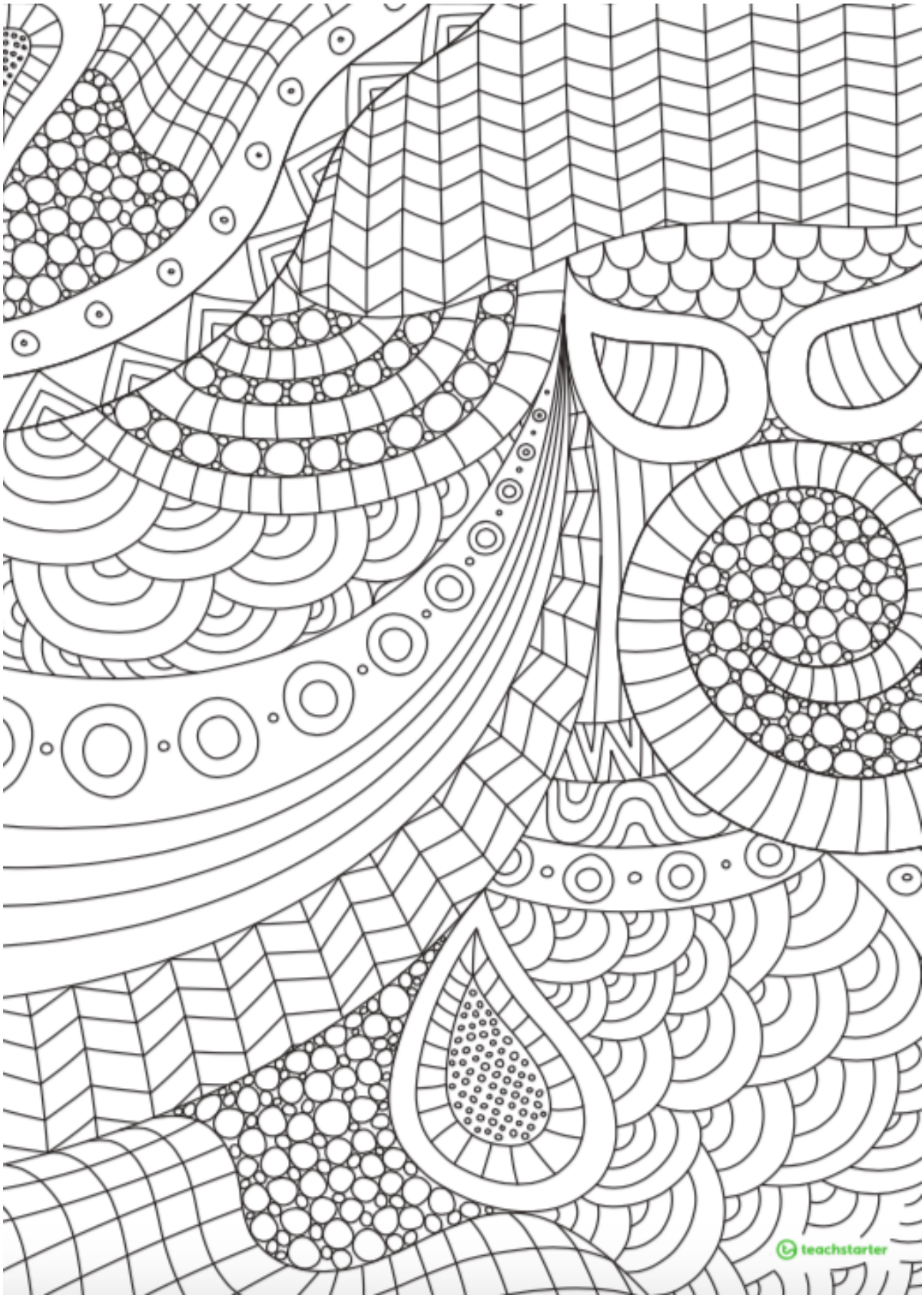
teachstarter